1.º

AVALIAÇÃO DIAGNÓSTICA

MATEMÁTICA

INFORMAÇÃO:

NOME: _____ DATA: ___/___/___

ESCOLA: _____ RUBRICA DO DOCENTE: _____

1 – Observa a imagem.

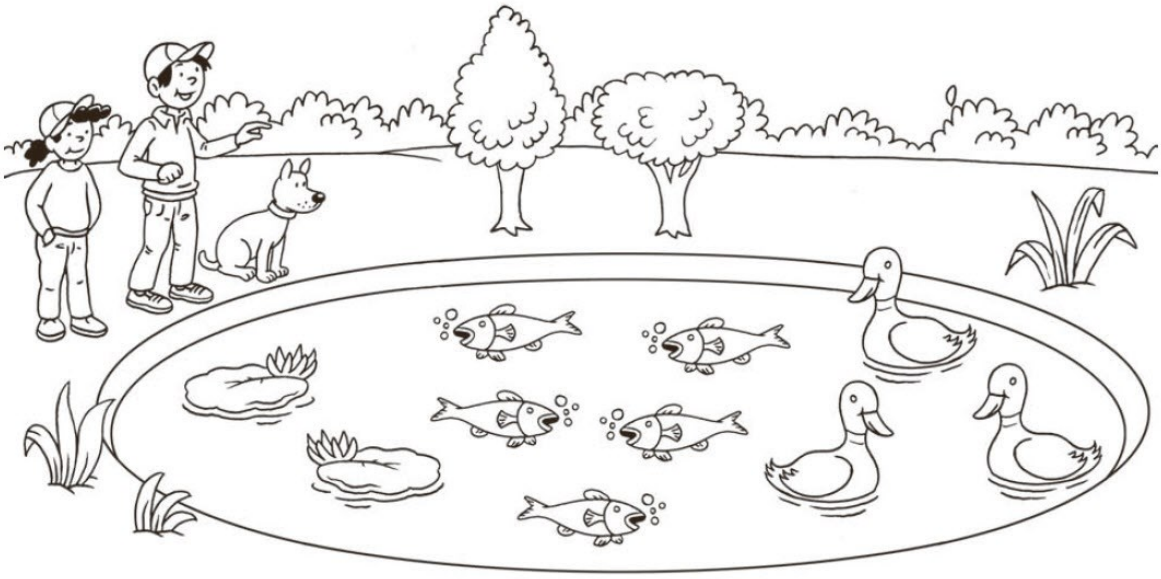

• **Pinta** tantos elementos quantos os que vês na imagem anterior.

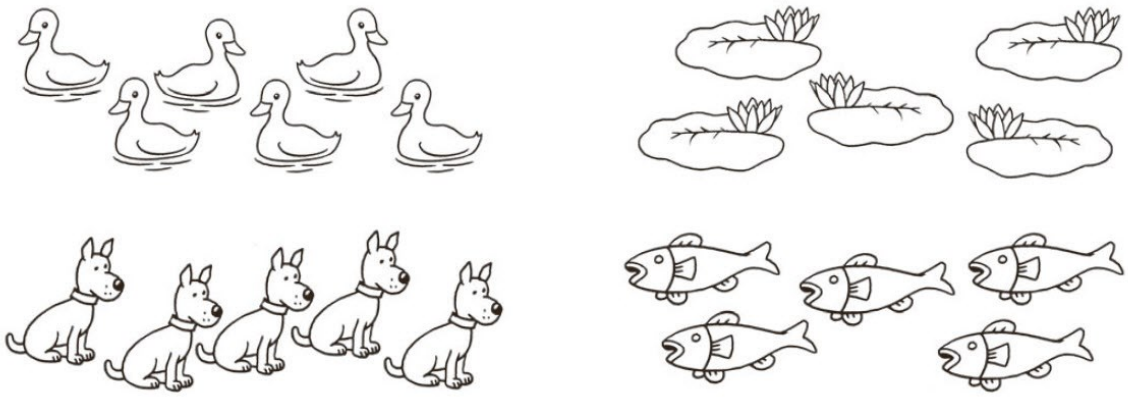

• **Circunda** o conjunto de animais que existe em **maior** quantidade.

• **Desenha** um ninho **em cima** da árvore **maior**.

2 – **Pinta** o círculo onde está o número que corresponde à tua idade.

8 3 6 4 7 5

3 –

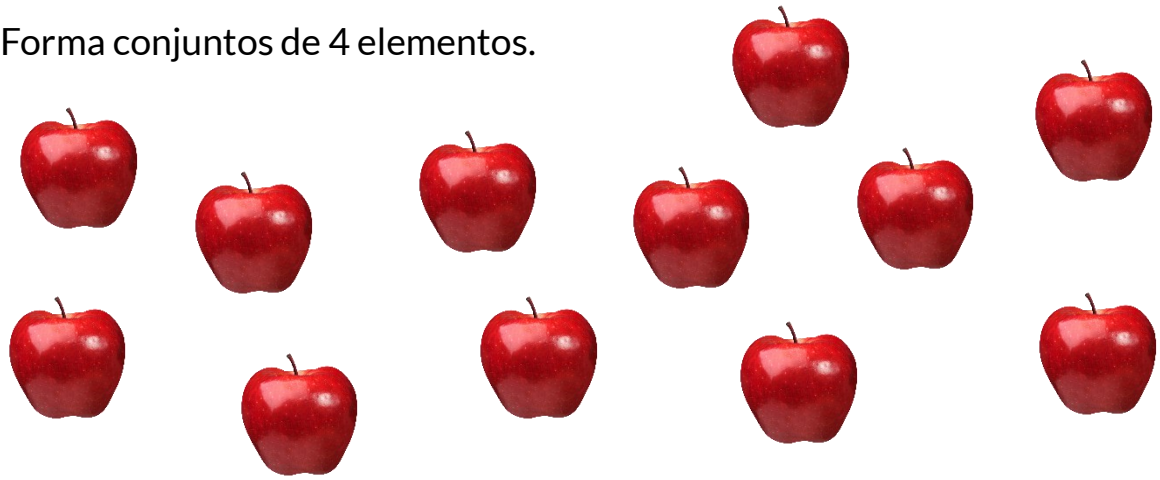

Forma conjuntos de 4 elementos.

• **Conta** o número total de maçãs e regista. Podes usar traços ou números.

4 –

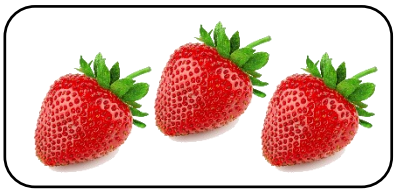

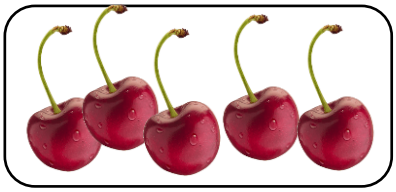

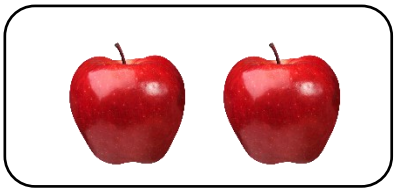

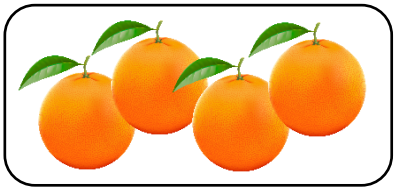

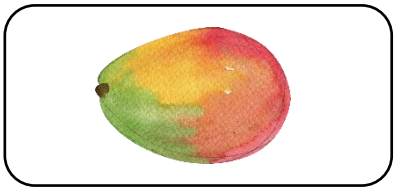

Liga corretamente, utilizando cores diferentes.

2

4

3

1

5