2º ANO

# MATEMÁTICA

RUBRICA :

**Nome :** _____

**Data :** ___/___/____

INFORMAÇÃO : _____

**1 –**

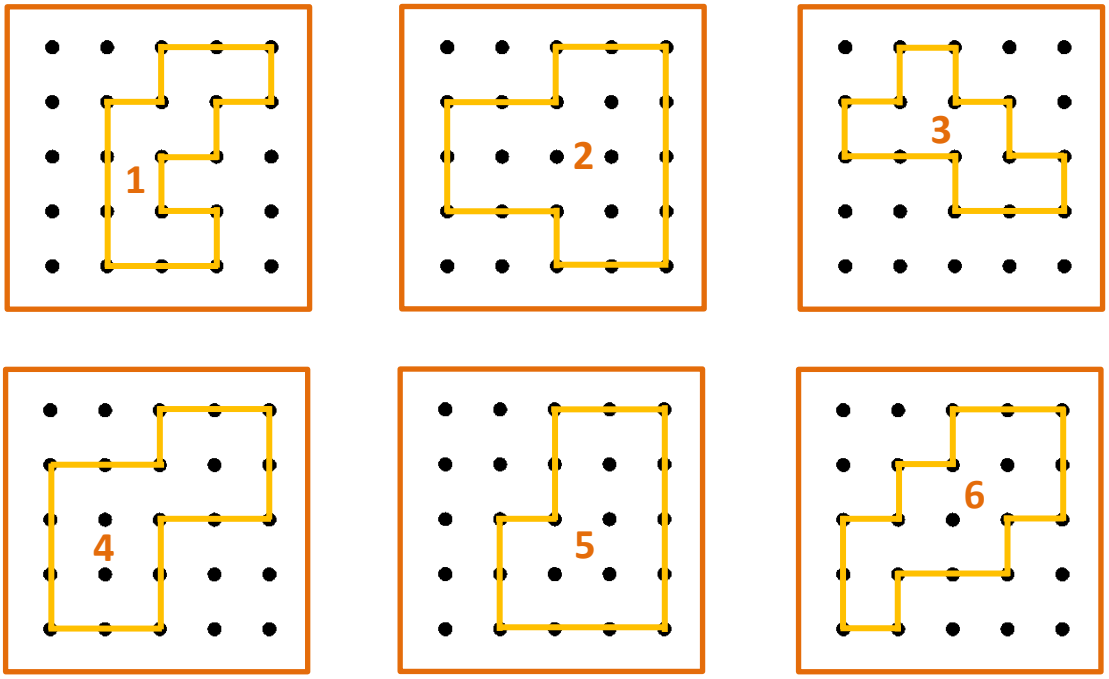

**Observa as figuras.**

**2 – Representa no teu geoplano as figuras e regista as suas áreas.**

| Figura | 1 | 2 | 3 | 4 | 5 | 6 |
|---|---|---|---|---|---|---|
| Área em 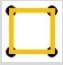 | | | | | | |
| Área em 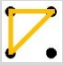 | | | | | | |

**3 – Constrói no teu geoplano três figuras diferentes com a área de 7** 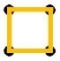 **.**

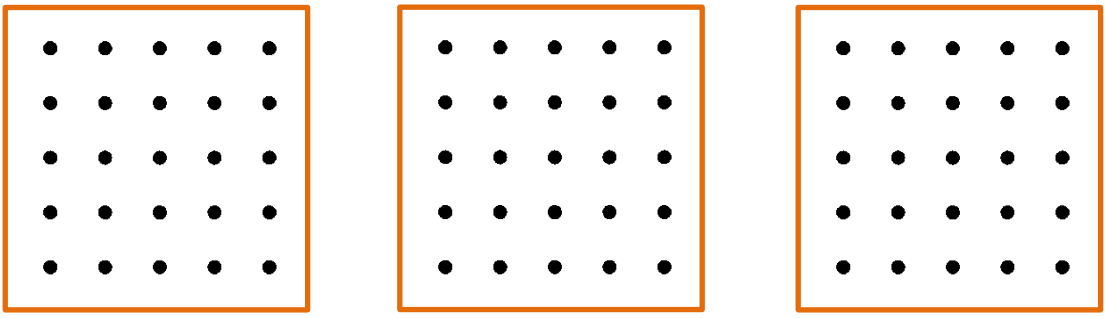