2º ANO

MATEMÁTICA

RUBRICA :

Nome : _____

Data : ___/___/____

INFORMAÇÃO : _____

1 –

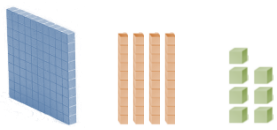

Completa, conforme o exemplo.

C	D	U
1	4	7

cento e quarenta e sete

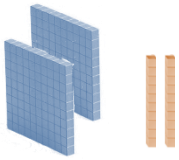

C	D	U

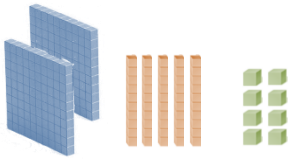

C	D	U

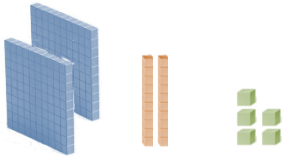

C	D	U

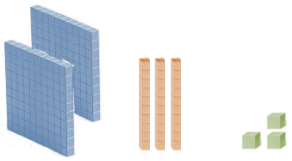

C	D	U

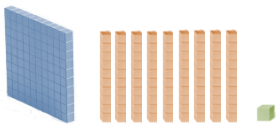

C	D	U

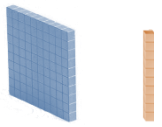

C	D	U

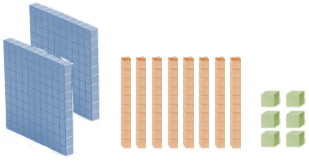

C	D	U

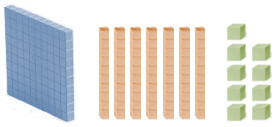

C	D	U

2 – Escreve os números do exercício anterior:

por ordem crescente

☆ < ☆ < ☆ < ☆ < ☆ < ☆ < ☆ < ☆ < ☆

por ordem decrescente

☆ > ☆ > ☆ > ☆ > ☆ > ☆ > ☆ > ☆ > ☆