1º ANO

MATEMÁTICA

RUBRICA :

Nome : _____

Data : ___/___/____

INFORMAÇÃO : _____

Cobre e completa.

4	4	4	4	4	4	4	4	4	4	4	4	4
4	4											

Pinta 4 pérolas do colar.

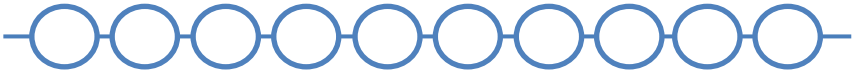

Forma grupos de 4 balões.

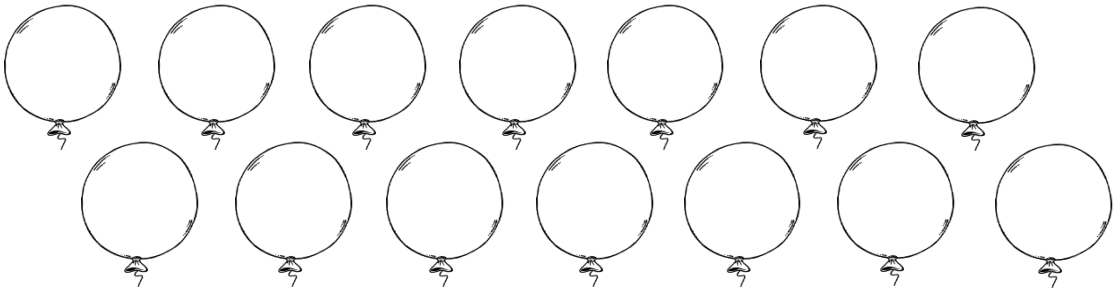

Escreve o número ou desenha o número de elementos representados em cada grupo.

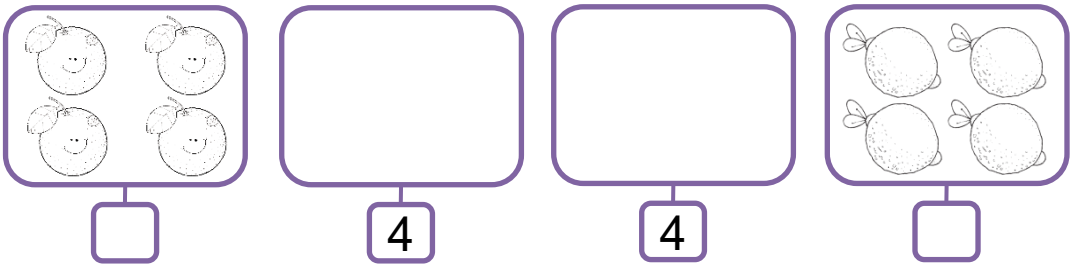

Completa a sequência.

•	••	•••	••••	•	••	•••	••••									
1	2	3	4	1												

Liga cada grupo ao número e ao cartão correspondente ao número de elementos.

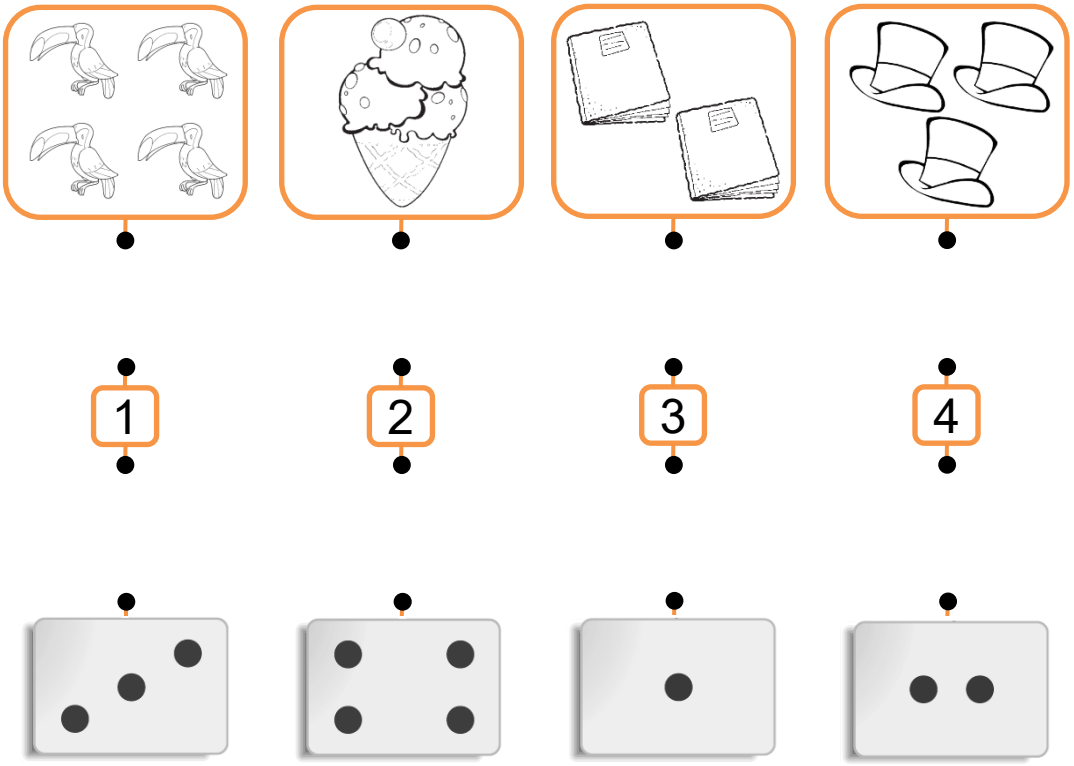

Pinta a quantidade indicada.

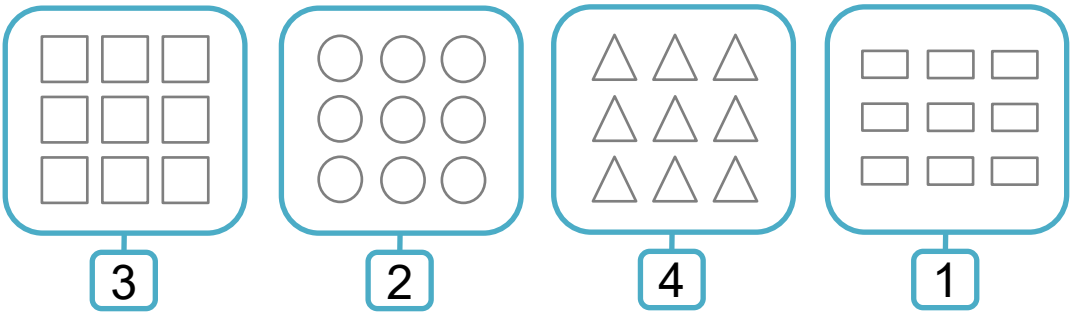

Descobre o padrão e completa-o.

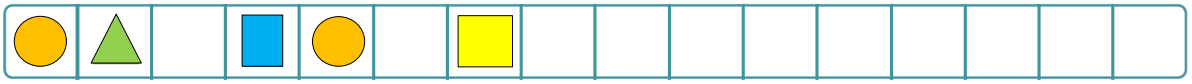

Completa a sequência numérica.

0	1	2	3	4	0	1										