2º ANO

MATEMÁTICA

RUBRICA :

Nome : _____

Data : ___/___/____

INFORMAÇÃO : _____

FICHA 6

1 – Escreve o tempo em cada relógio.

1
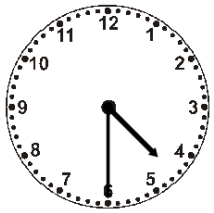

2
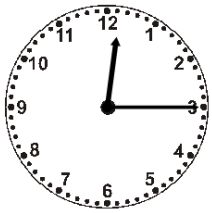

3
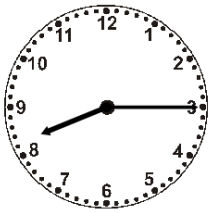

4
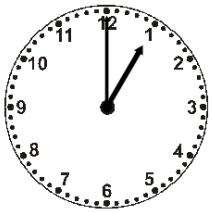

5
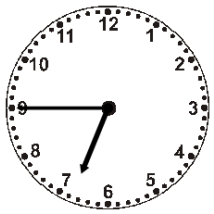

6
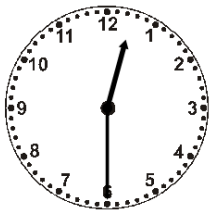

7
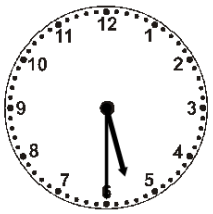

8
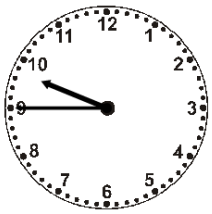

9
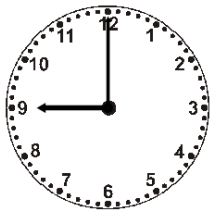

10
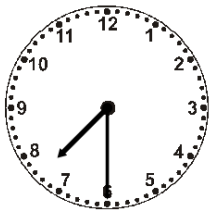

11
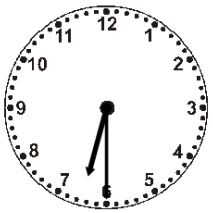

12
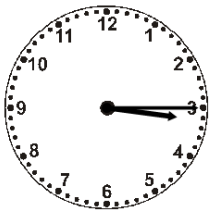

2 – Desenha no relógio da direita a passagem do tempo.

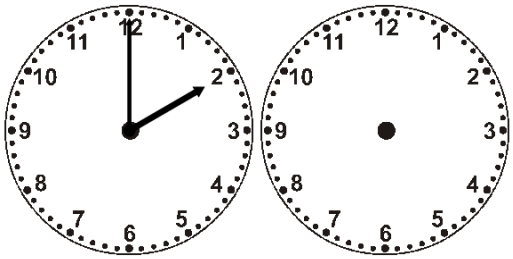

Que horas serão daqui a 2 horas e 15 minutos?

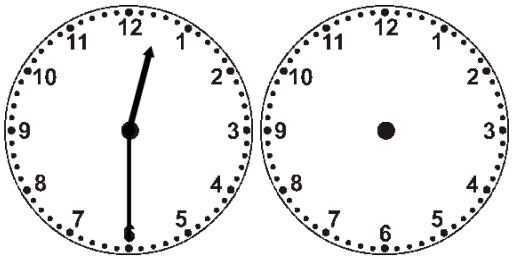

Que horas serão daqui a 3 horas e 15 minutos?

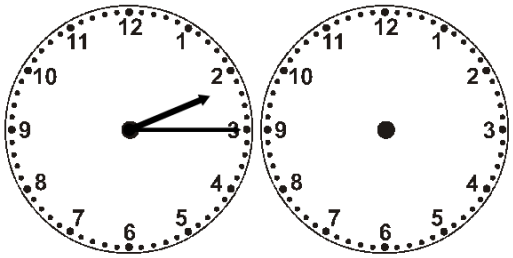

Que horas serão daqui a 4 horas e 45 minutos?

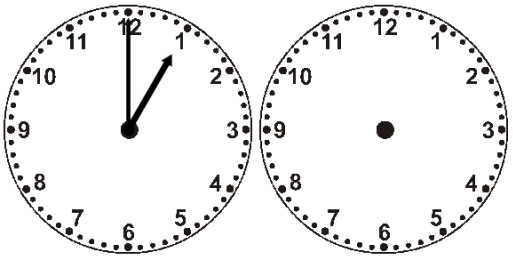

Que horas serão daqui a 1 hora e 30 minutos?